HW#6 Due Feb 10, 2022
From Problem and Applications of Mankiw book, Chapter 4 The Market Forces of Supply and Demand
#1 Answer only part (b) and (e). Follow the instruction of the question and, in addition, and describe the market mechanism that causes the change in the market equilibrium.

3. Consider the market for minivans. For each of the events listed here, identify which of the determinants of demand or supply are affected. Also indicate whether demand or supply increases or decreases. Then draw a diagram to show the effect on the price and quantity of minivans.

   a. ~~People decide to have more children.~~

   b. A strike by steelworkers raises steel prices.

   c. ~~Engineers develop new automated machinery for the production of minivans.~~

   d. ~~The price of sports utility vehicles rises.~~

   e. A stock market crash lowers people's wealth.

#2

11. Suppose that the price of basketball tickets at your college is determined by market forces. Currently, the demand and supply schedules are as follows:

Price	Quantity Demanded	Quantity Supplied
$4	10,000 tickets	8,000 tickets
8	8,000	8,000
12	6,000	8,000
16	4,000	8,000
20	2,000	8,000

   a. Draw the demand and supply curves. What is unusual about this supply curve? Why might this be true?

   b. What are the equilibrium price and quantity of tickets?

   c. Your college plans to increase total enrollment next year by 5,000 students. The additional students will have the following demand schedule:

Price	Quantity Demanded
$4	4,000 tickets
8	3,000
12	2,000
16	1,000
20	0

Now add the old demand schedule and the demand schedule for the new students to calculate the new demand schedule for the entire college. What will be the new equilibrium price and quantity?

3.b

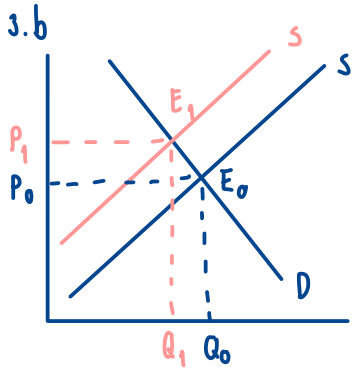

At point E_0, this is equilibrium of normal situation. When a strike happens, the supplies of minimus decrease and shift left from Q_0 to Q_1 and also the price increases from P_0 to P_1

3.e

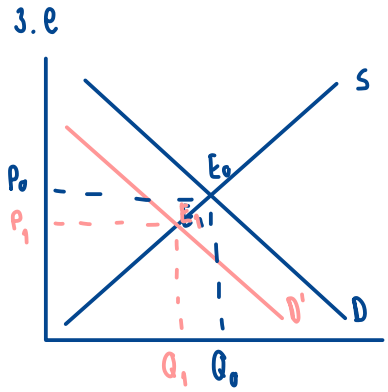

At point E_0, Normal situation of market. When the stock market crashes, people's wealth decrease that make demands to buy minivans to decrease and shift left. The company has to decrease their price from P_0 to P_1 and reduce production from Q_0 to Q_1

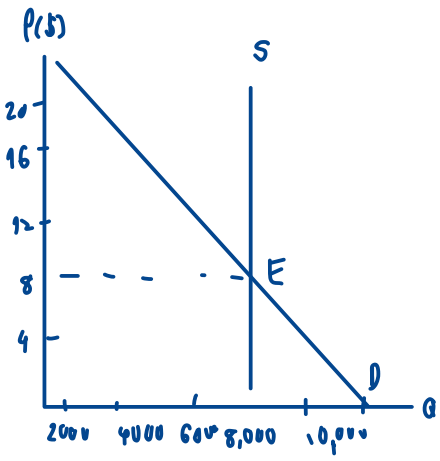

c)

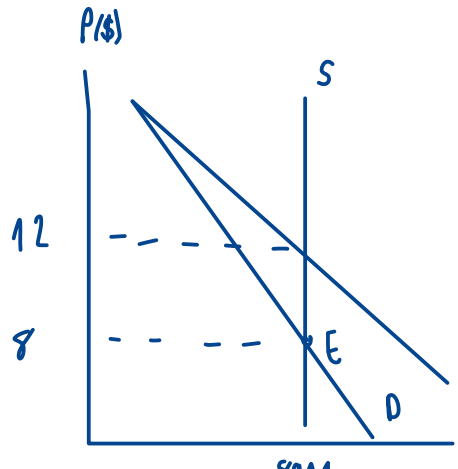

The new equlibrium of quantity demand is 8000 tickets at price 12$